Number Formation and Representation 1 to 5 Activity

Practise forming the numerals 1, 2, 3, 4 and 5. Then, find the number shape which represents the number and match it to the numeral.

1	2	3	4	5

visit twinkl.com

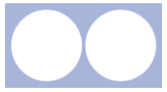	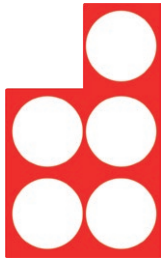		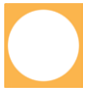	

twinkl.com